Tuesday 9th February 2021

Hello everyone,

I hope you enjoyed the amazing snow yesterday! I really enjoyed seeing your snowmen! What brilliant creations.

Here is the home learning today. Don't forget to enjoy the snow today again!

Mrs Cole

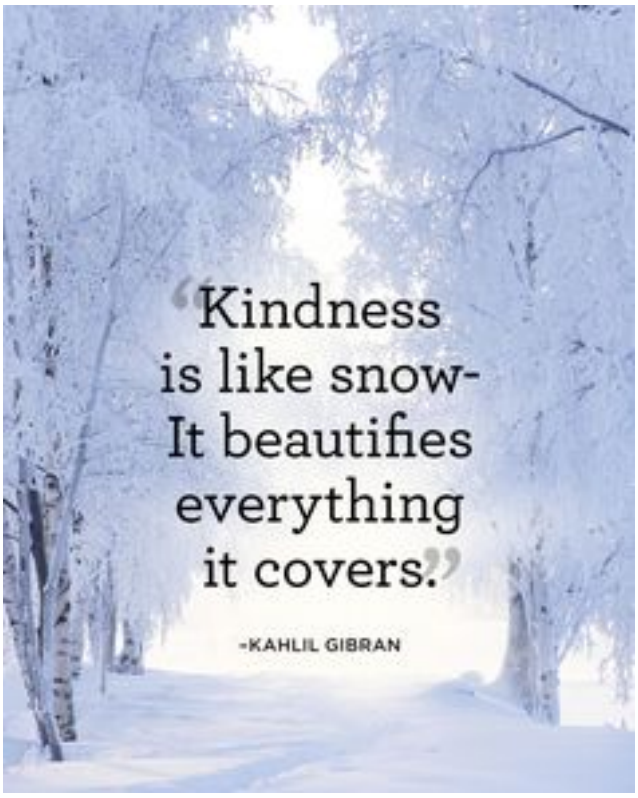

Subject Resources List

Handwriting:

- Whiteboard
- Whiteboard pen
  OR
- Pencil
- Exercise Book/Paper

Phonics:

- Whiteboard
- Whiteboard pen
- Pencil
- Exercise book

Maths:

- Pencils
- Paper or exercise book
- Whiteboard and whiteboard pen
- Your homemade Base 10 (e.g. Lego)
- 100 square

Science:

- Some vegetables
- Pencil
- Paper or exercise book
- Phonics mat

Handwriting (10 minutes)	**Can you practice the letter z?** **Try writing:** z buzz zebra buzzy The zebra and a buzzy bee. This video might help: 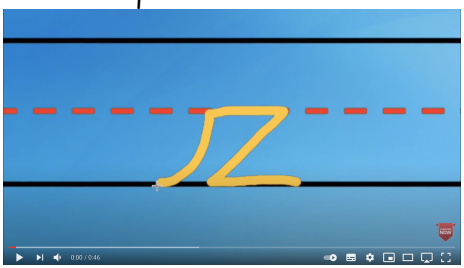 https://www.youtube.com/watch?v=7NuGXdxthyc

Phonics Group 1 (20-30 minutes)	**Today we are learning the 'ew' digraph. Watch the teaching video below:** 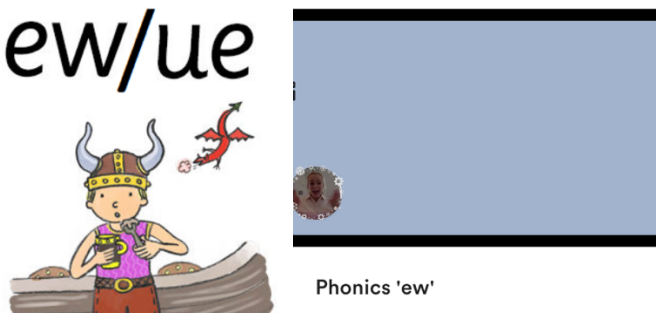 https://www.loom.com/share/b23a2f10e7e840fdba0a5b4fe93a793a **Task:** Read the 'ew' and 'oo' (same sound) words then make sentences from them until you've used all the words. Read the sentences aloud using punctuation. few, stew, chew, knew, shampoo, poo, roof
Phonics Group 2 (20-30 minutes)	**Today we are revising the 'are' trigraph.** 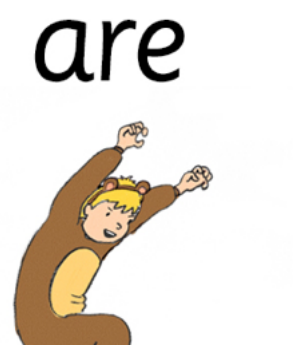 are are dare to find the bear **Task:** Read the words and try to make three sentences using two of the homophones. **For example:** There was a pair of pears in the fruit basket. pair hair bare fare pear hare fair bear

Maths (20 minutes)	**Today in maths we are learning to compare numbers to 50.** Have a go at the questions below: this follows yesterday's learning! **Task A: Watch the video where I go through the questions and have a go at answering the questions!** 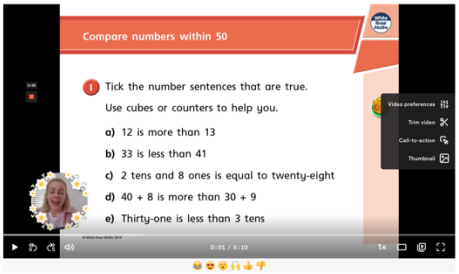 Year 1 Maths Questions https://www.loom.com/share/a6562010ff124af9b3d58b9371872ebb **Task B: Complete the questions independently.** **Questions:** **1** Tick the number sentences that are true. Use cubes or counters to help you. **a)** 12 is more than 13 **b)** 33 is less than 41 **c)** 2 tens and 8 ones is equal to twenty-eight **d)** 40 + 8 is more than 30 + 9 **e)** Thirty-one is less than 3 tens **2** Write the missing phrase. greater than / less than / equal to **a)** 22 is _____ 29 **b)** 41 is _____ 4 tens **c)** Forty-six is _____ 40 + 3 **d)** 40 + 8 is _____ one more than 47

3 Write <, > or = in each circle.

24 ◯ 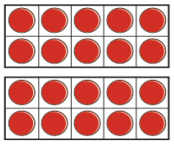

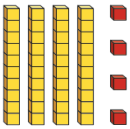 ◯ 3 tens and 14 ones

4 Complete the table.

Write or draw your answers.

	is more than	
	=	
	>	
	is less than	
	is equal to	

Extension questions:

Task A choose at least 1

Task B choose at least 2

1)

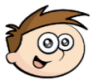

Teddy is comparing two numbers.

My number is larger than 19 but not one more than 19

23 > ☐

What could Teddy's number be?

What can't it be?

Parent answer:

Teddy's number could be 21 or 22 It can't be 20 as this is one more than 19

2)

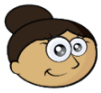

Dora compares the two values.

23 < 3 tens and 3 ones

Change one thing in the values so they are equal.

Parent answer:

Dora could change 23 = 2 tens and 3 ones or 33 = 3 tens and 3 ones.

3)

Parent answer:

Pick two dominoes to represent two two-digit numbers.
For example,

43

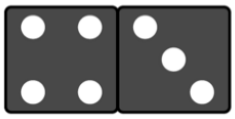

21

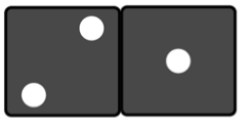

Then compare them using <, > or =
43 > 21 21 < 43
Explain how you know.

Children could do this with a partner.

Possible response: 43 is larger than 21 as it has more tens.

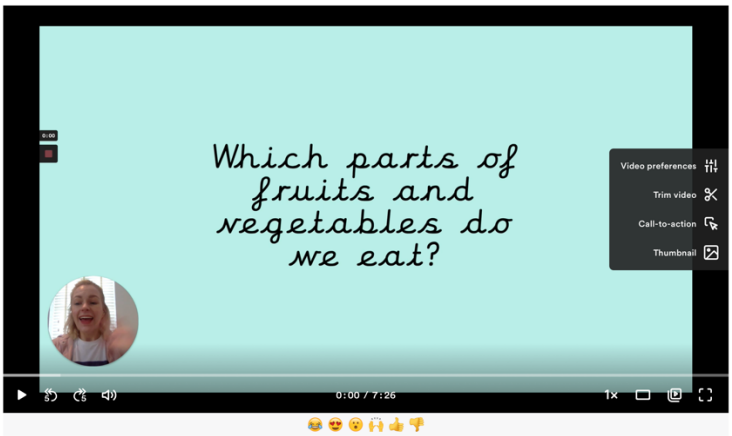

What parts of a plant do we eat?

Watch the teaching video below:

Science Tuesday 9th February 2021

https://www.loom.com/share/9cbf4382b3e04694b85ed0058a0a5f9f

Task:
Have a look in your home for some plants that you eat and fill in this chart.

Name:

Date:

LO: To recognise which parts of plants we eat.

Name of plant	Which part do we eat?	Picture

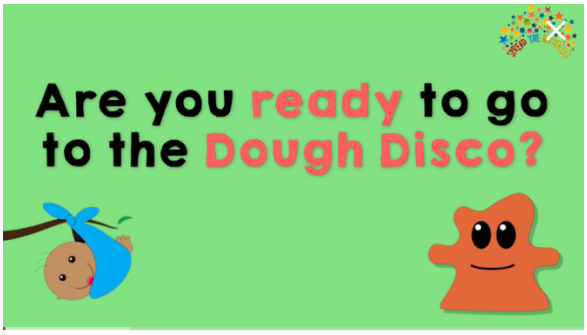

Story time/ Dough Disco

Watch the video below:

https://www.youtube.com/watch?v=jHERIBXIOWE

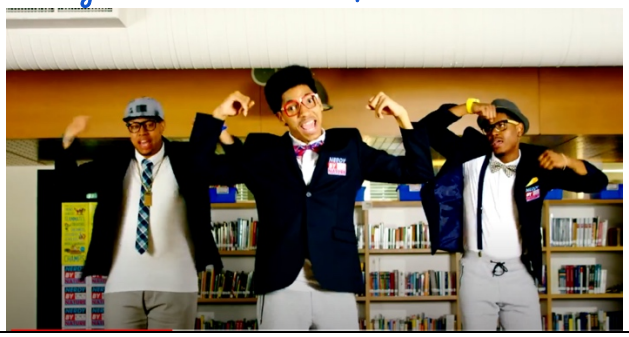

Cosmic Kids Yoga/Singing

If you would like to, you could do some silly singing!

https://www.youtube.com/watch?v=BQ9q4U2P3ig